NOME: _____

TURMA:_____DATA:_____/_____/_____

1-

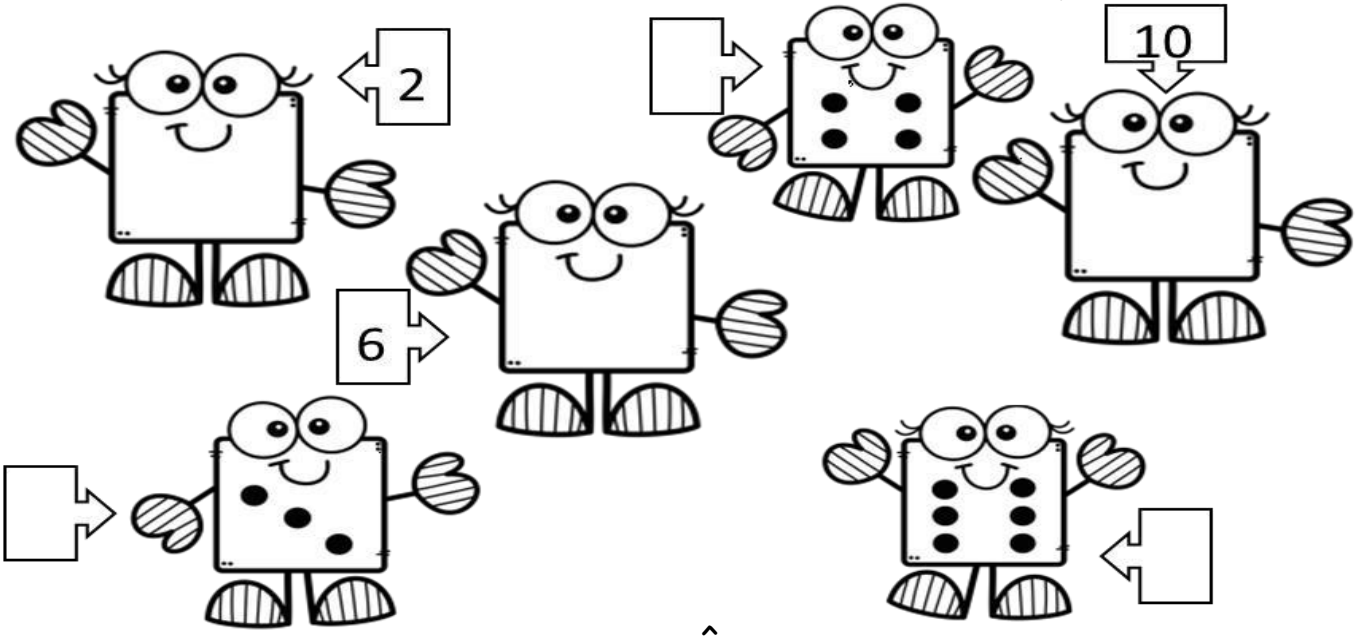

COMPLETE COM ● OU NÚMEROS DE ACORDO COM A QUANTIDADE.

2-

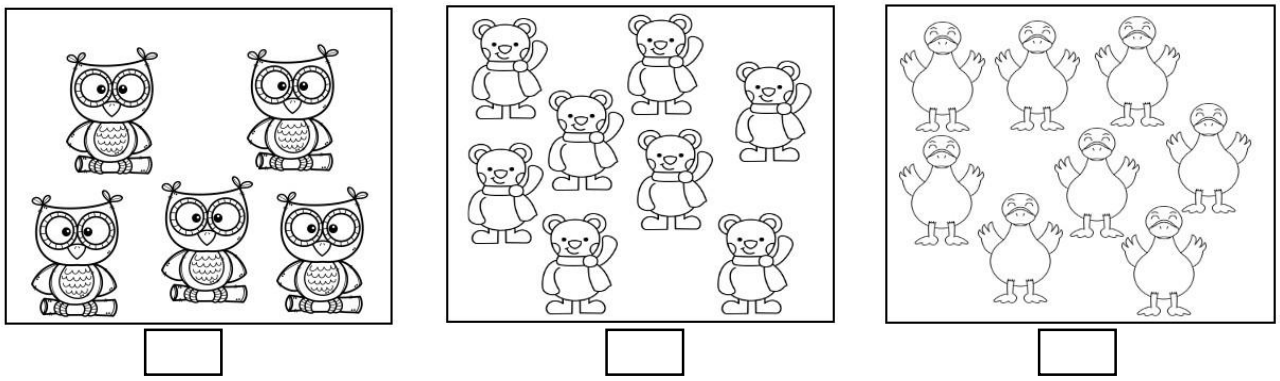

FAÇA UM X NOS QUADROS QUE TÊM A MESMA QUANTIDADE DE ANIMAIS.

3-

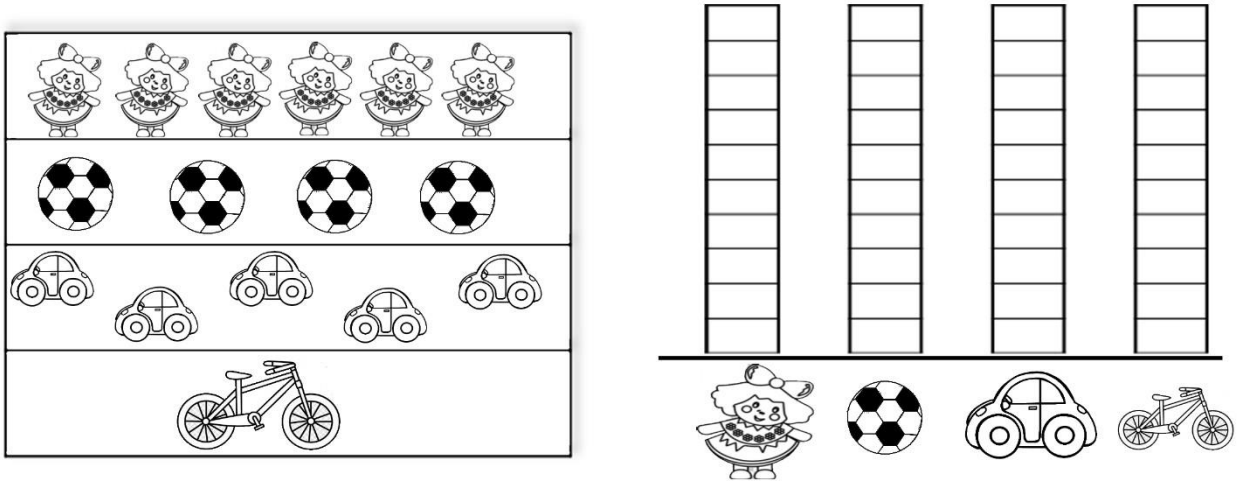

PINTE OS QUADRINHOS COM A QUANTIDADE DE BRINQUEDOS DE CADA PRATELEIRA. CADA QUADRINHO REPRESENTA UM BRINQUEDO.

4- DESENHE O CONJUNTO QUE VEM ANTES E DEPOIS.

ANTES		DEPOIS	ANTES		DEPOIS
	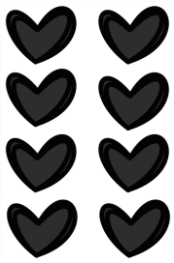			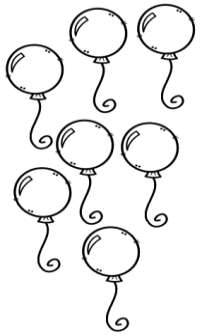	
	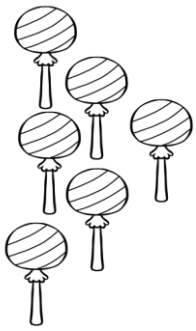			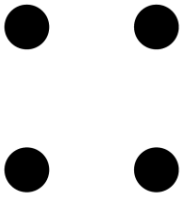	

5- ESCREVA O NÚMERO VIZINHO.

ANTES		DEPOIS	ANTES		DEPOIS
	4			1	
	6			9	

@sosprofessoratividades.com

6-OBSERVE AS BOLINHAS, MONTE E RESOLVA AS ADIÇÕES.

a)

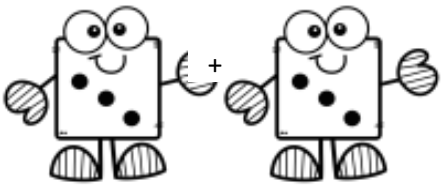

= ..... + ... = ...

b)

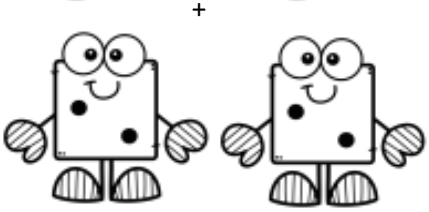

= ..... + ... = ...

c)

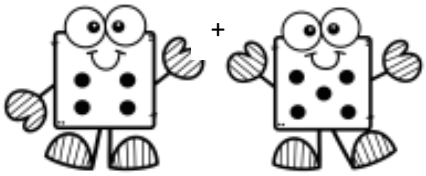

= ..... + ... = ...

d)

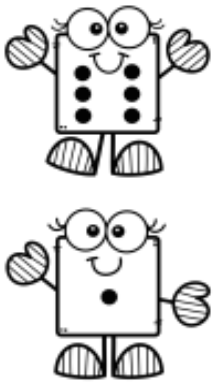

.....

+ .....

.....

e)

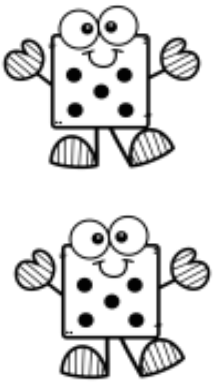

.....

+ .....

.....

f)

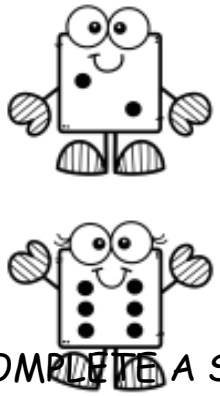

.....

+ .....

.....

g)

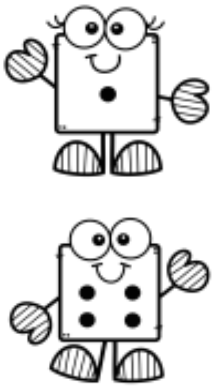

.....

+ .....

.....

7- COMPLETE A SEQUÊNCIA NUMÉRICA.

1	8	9	4	5 11	
	14				18
	20	21		23	
25		27		29	

@sosprofessoratividades.com